Using Trigonometry To Solve For Angles

Topic 27 Quiz – Version PRATICE

1)

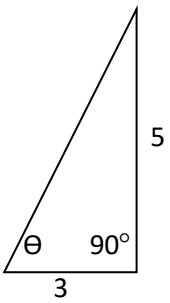

2)

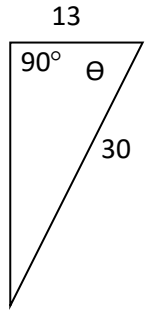

3)

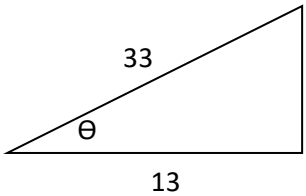

4)

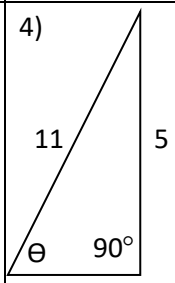

5)

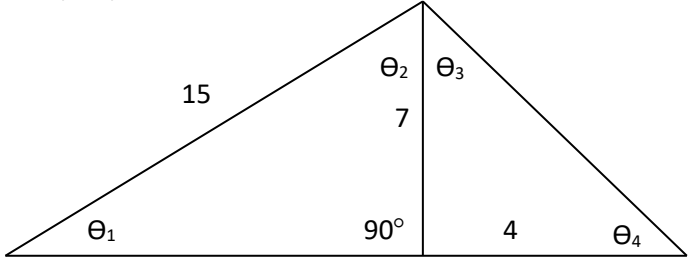

Find the values of Θ_1 , Θ_2 , Θ_3 & Θ_4

6)

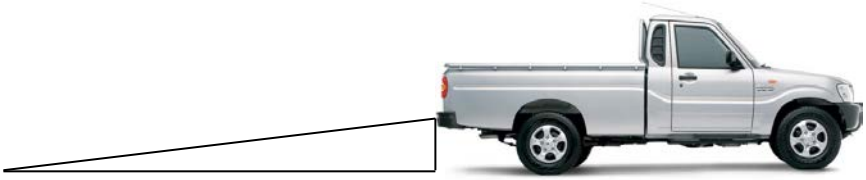

I want to build a truck ramp and have been told that the best ramp would have a slope of $\frac{2}{5}$ What is the degree for the angle of inclination?

7)

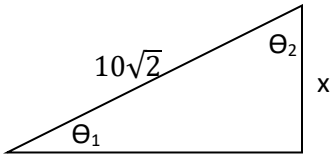

For what values of x will $\Theta_1 > \Theta_2$