Topic 26: Using Trigonometry to solve for the length of sides

Quiz Version PRACTICE

1)

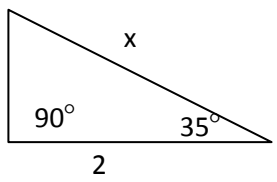

2)

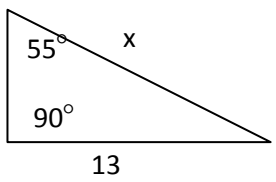

3)

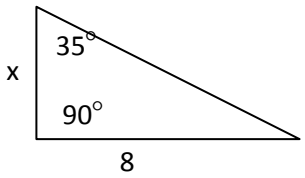

4)

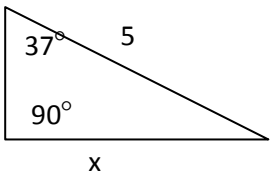

5)

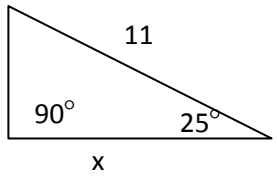

6)

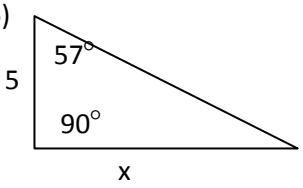

7)

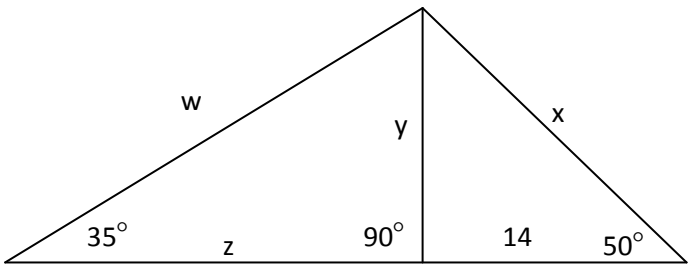